Entry 2: Count up to 100

1.

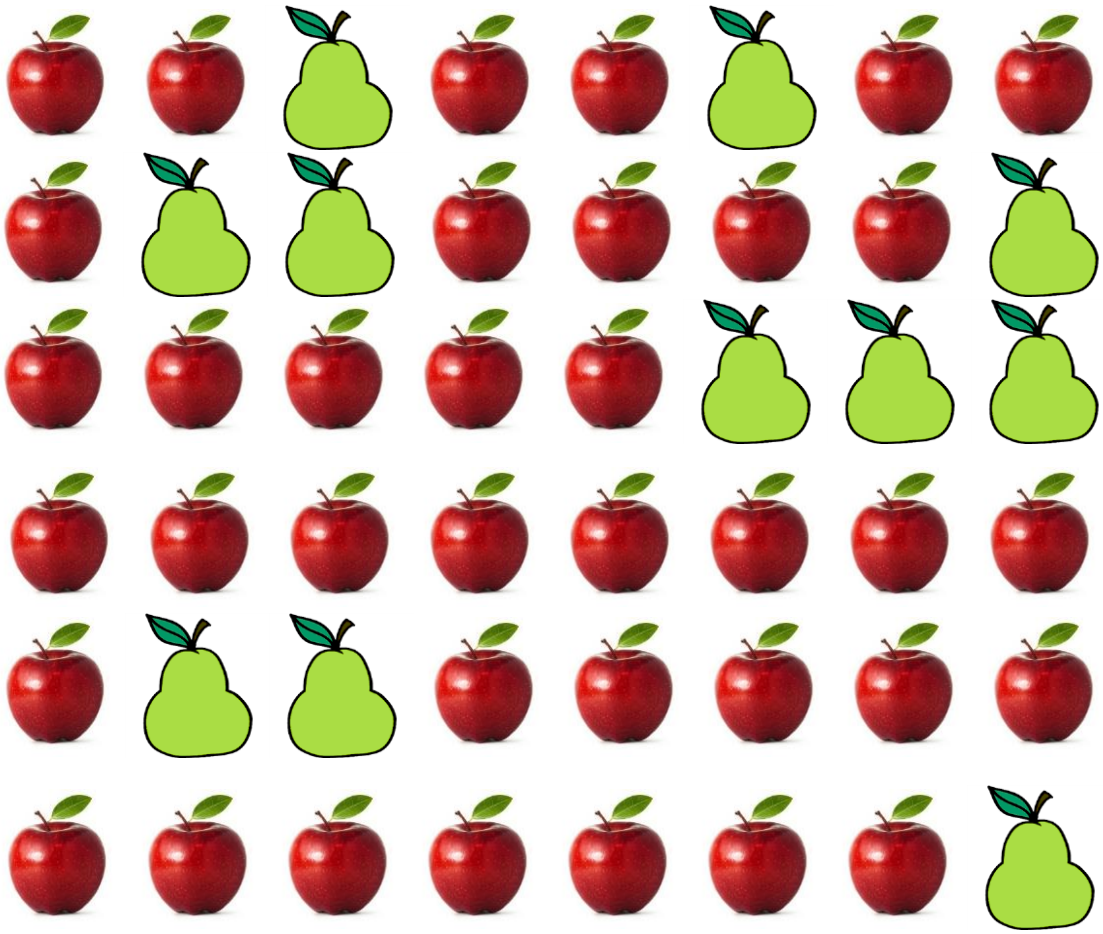

Sidra has some apples and some pears. How many apples does she have?

Answer: …….

2.

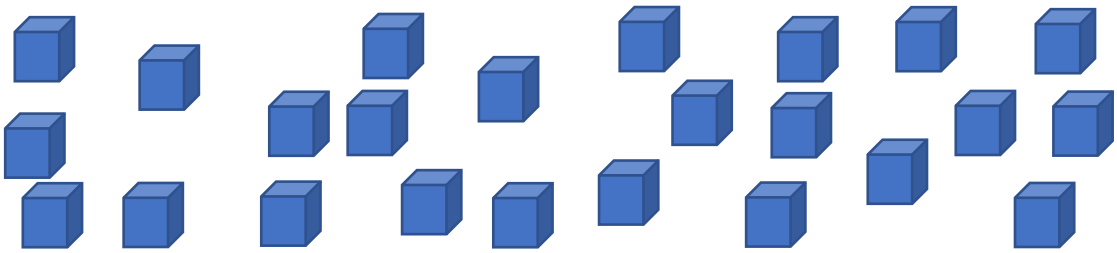

Jane needs 26 cubes to build a shape. Does she have enough cubes?

Answer: …….

3. Continue this number pattern.

43, 44, 45, …, 47, ….., ….., 50

4. Fill in the blank spaces in the pattern below.

….., ….., 72, 73, 74, 75

5. Put these numbers in order, starting with the largest.

16 25 13 0 52 86

Answer: …….

6. Jane completes a number pattern, like below. Is she right?

18, 19, 81

Answer: …….