Preschool Numeracy

At preschool level, we concentrate on developing numeracy alongside other vital early years' skills.

The numeracy sheets here are designed to be completed with input from the mentor and used alongside plenty of our hands-on activities.

MagiKats

Student: Date:

Preschool Maths

Sheet 1

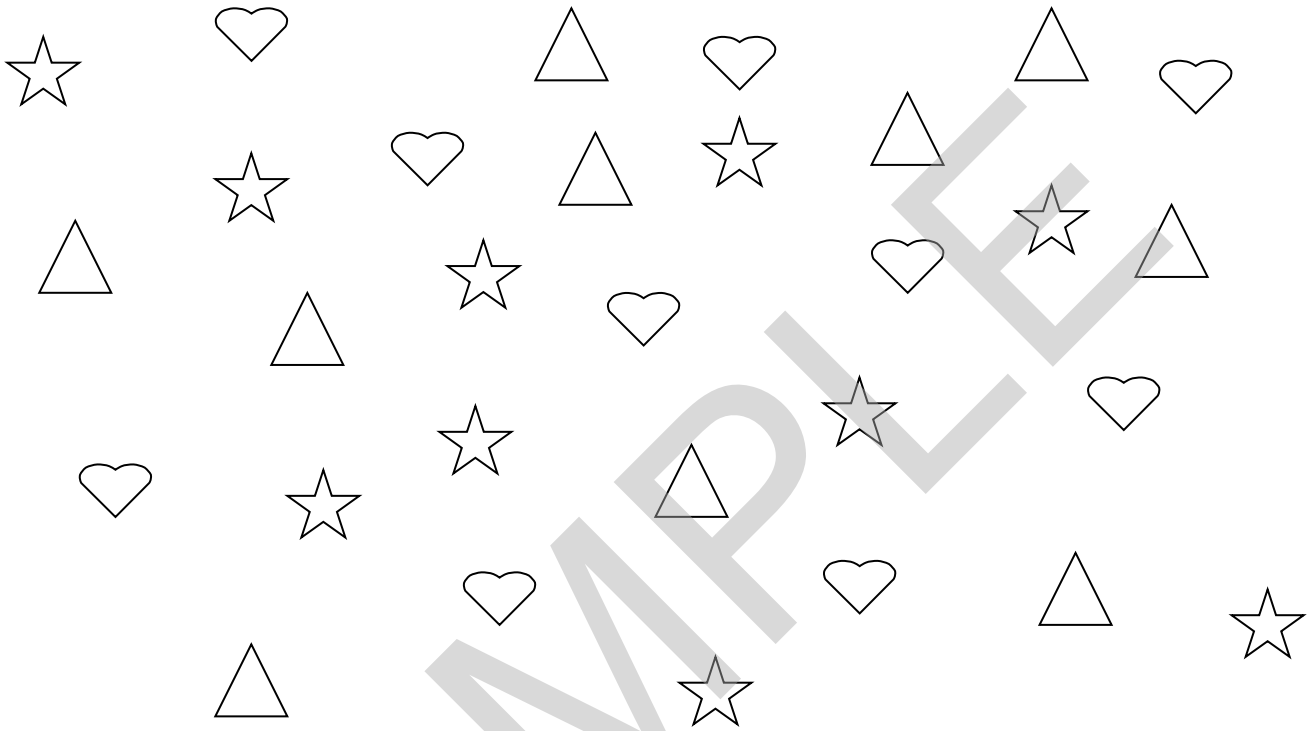

Colour 4 shapes red
Colour 6 shapes blue
Colour 3 shapes green

Colour 7 shapes yellow
Colour 5 shapes orange
Colour 5 shapes purple

How many?

Red _____

Blue _____

Purple _____

Orange _____

Yellow _____

Green _____

Green and purple _____

Blue and red _____

Yellow and orange _____

Blue and purple shapes _____

SAMPLE

Student: Date:

Preschool Maths Sheet 2

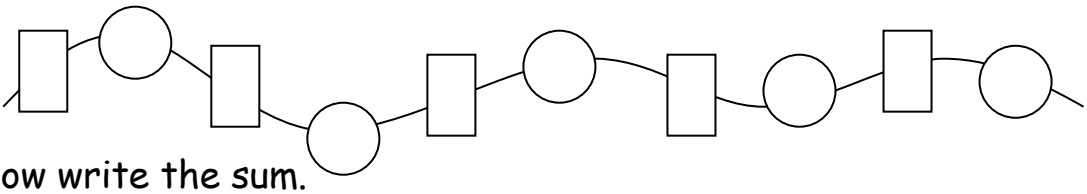

Colour five beads red and five beads blue.

Now write the sum.

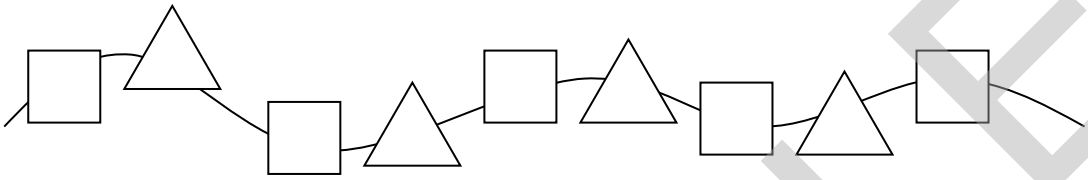

Colour five beads yellow and four beads green.

Now write the sum.

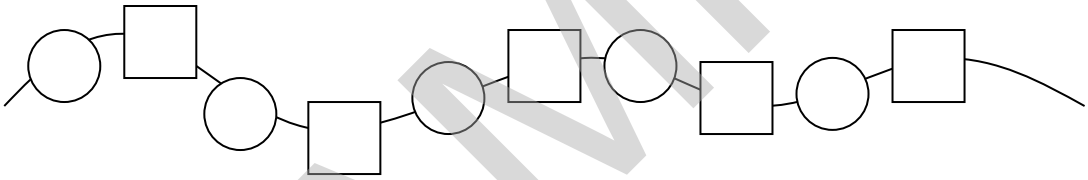

Colour six beads purple and four beads black.

Now write the sum.

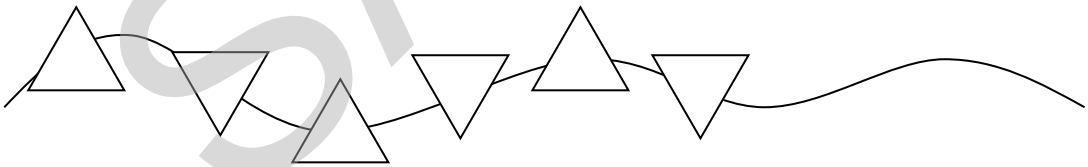

Colour three beads red and three beads green.

Now write the sum.

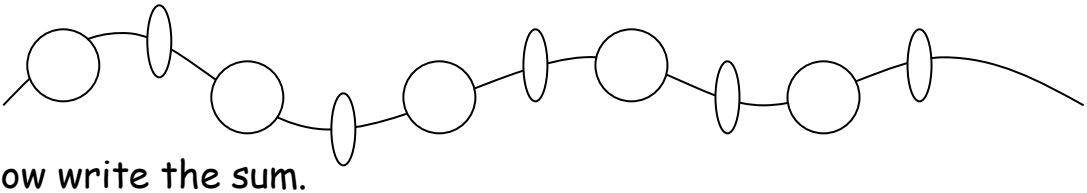

Colour two beads pink and eight beads blue.

Now write the sum.

SAMPLE

Student: Date:

Preschool Maths Sheet 3

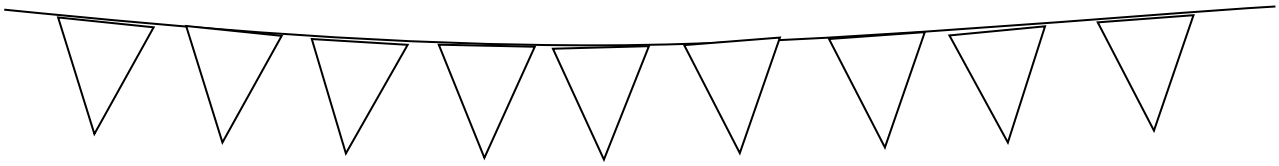

Colour the flags with three colours.

Now write the sum.

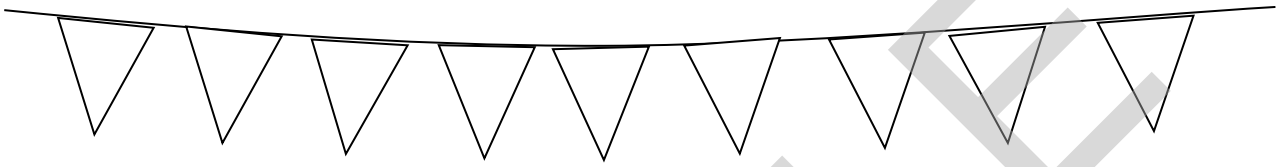

Colour the flags with three colours.

Now write the sum.

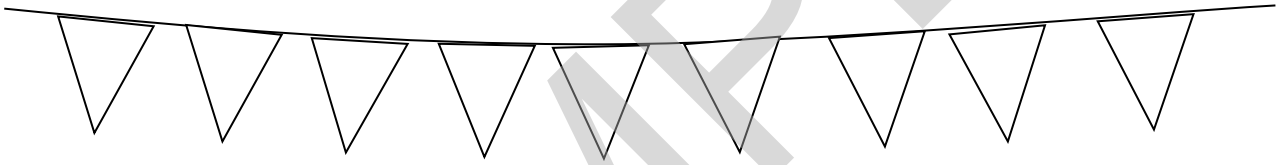

Colour the flags with three colours.

Now write the sum.

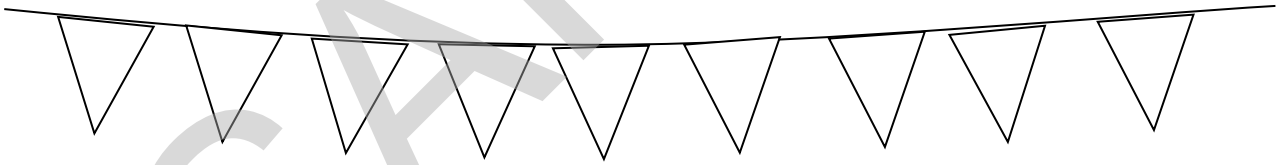

Colour the flags with three colours.

Now write the sum.

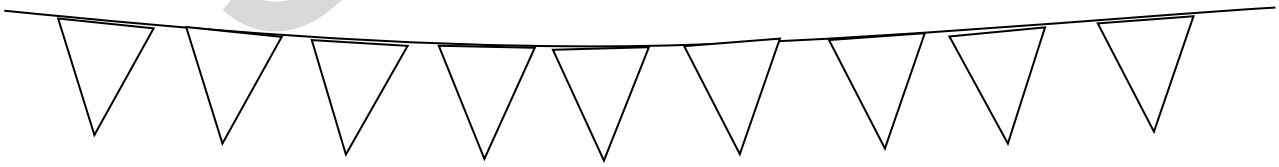

Colour the flags with three colours.

Now write the sum.

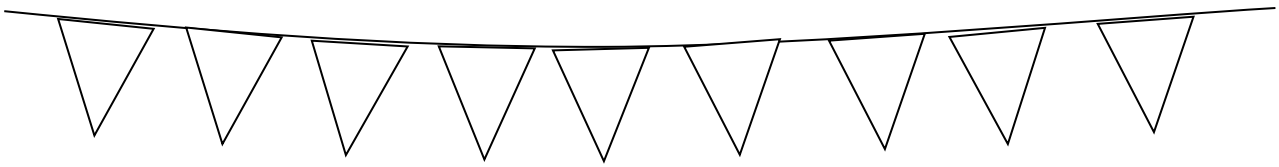

Colour the flags with three colours.

Now write the sum.

SAMPLE

Student: Date:

Preschool Maths Sheet 4

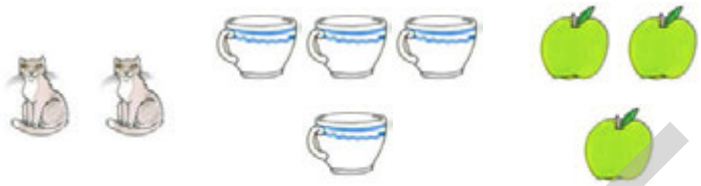

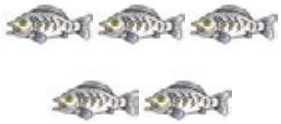

Count and match to the number.

2

3

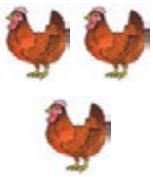

4

5

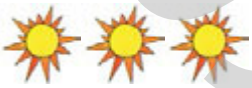

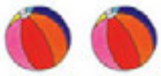

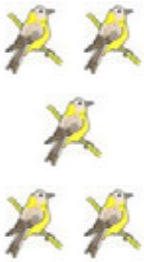

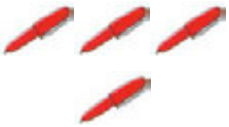

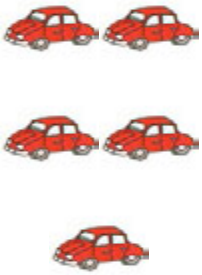

SAMPLE

Student: Date:

Preschool Maths Sheet 5

MagiKats

How many?

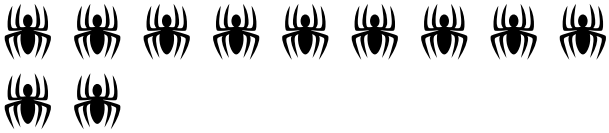

_____

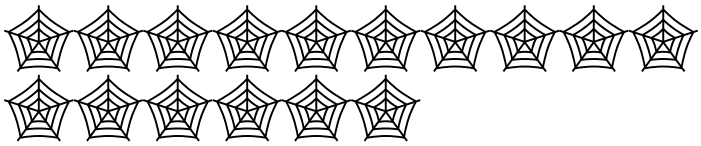

_____

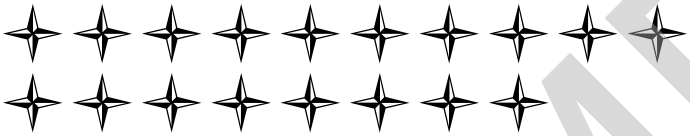

_____

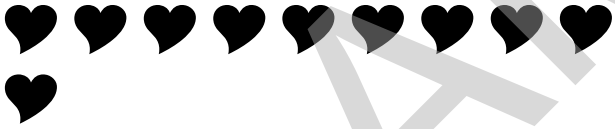

_____

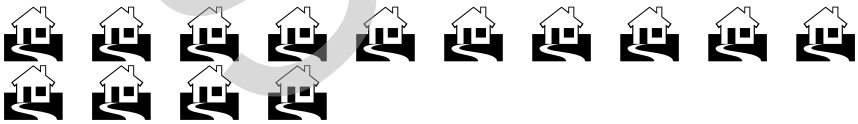

_____

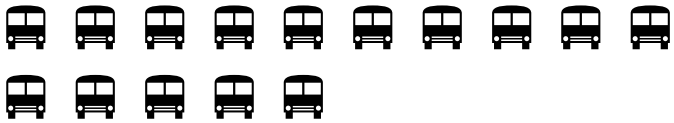

_____

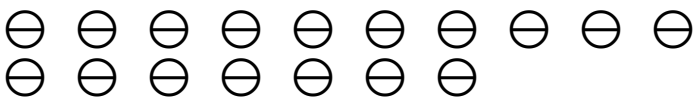

_____

SAMPLE

Student: Date:

Preschool Maths Sheet 6

Fill in the missing numbers.

	2		4	
	7		9	
	12		14	
	17		19	

1		3		
		8		10
11		13		
		18		20

SAMPLE

Student: Date:

Preschool Maths Sheet 7

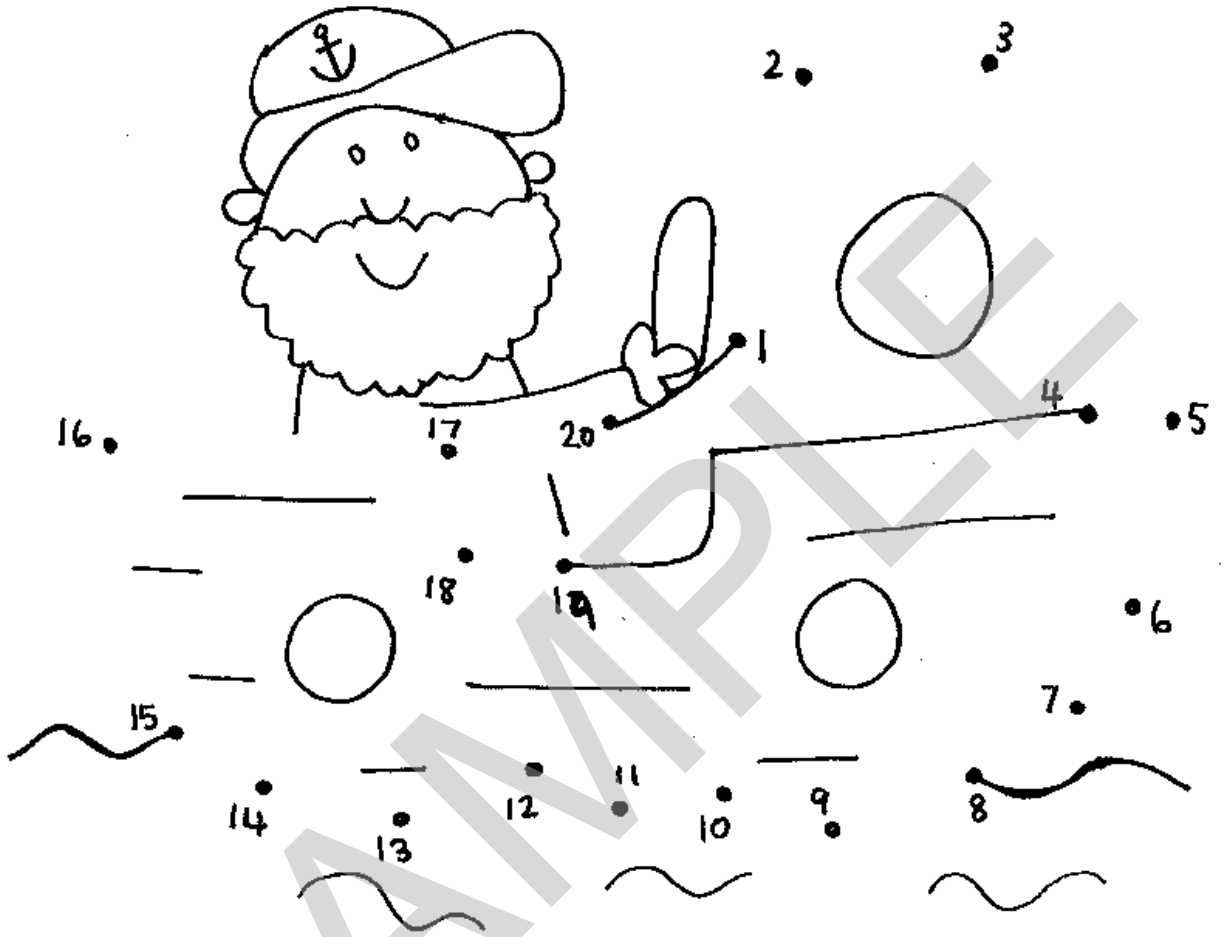

Join the dots.

SAMPLE

Draw seven fish in the sea. Colour the picture.

Student: Date:

Preschool Maths Sheet 8

Write in the number before and after:

	12	
	19	
	11	
	13	
	17	
	15	

	16	
	15	
	18	
	19	
	10	
	14	

SAMPLE

Student: Date:

Preschool Maths Sheet 9

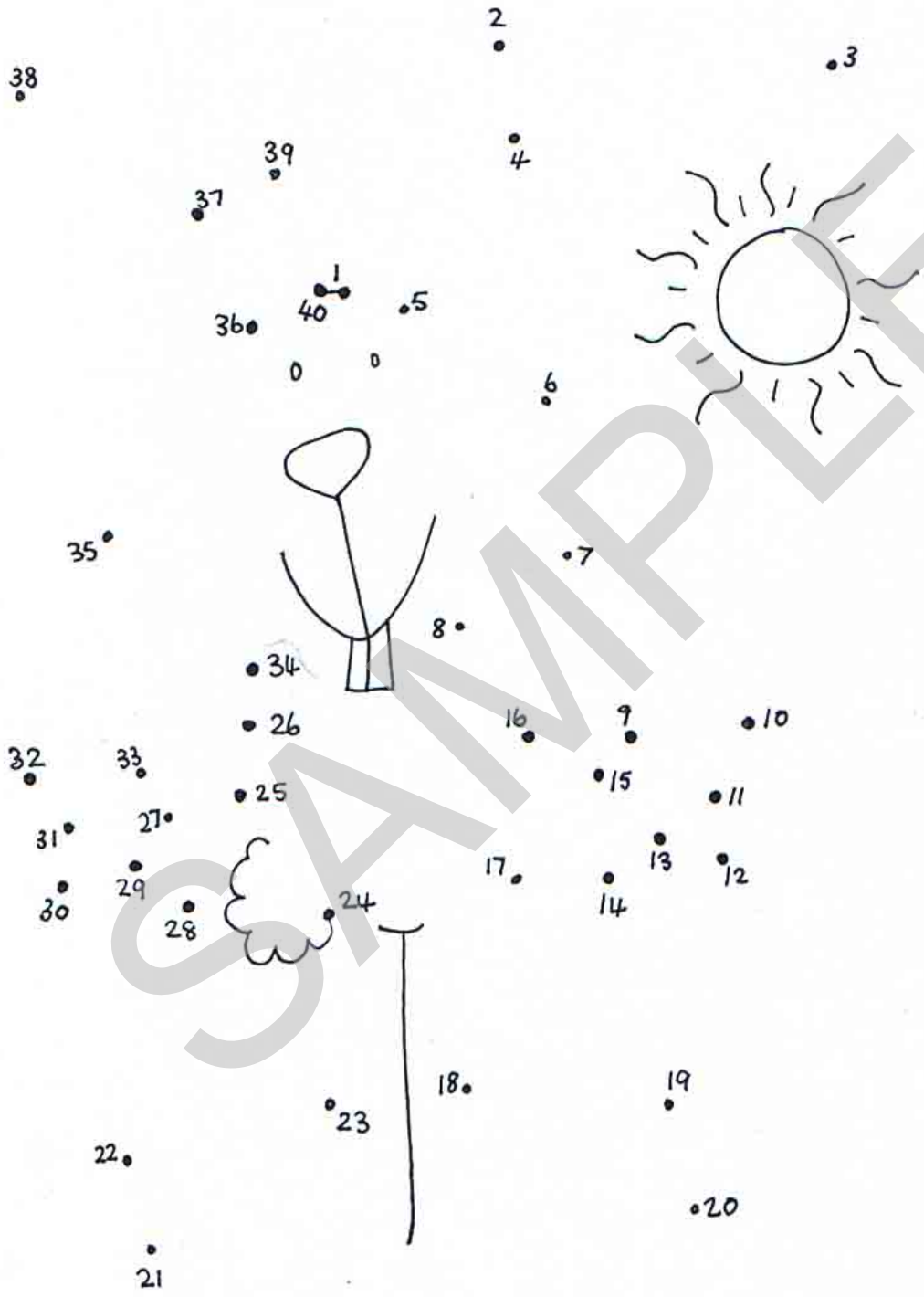

Join the dots. Draw five carrots for the animal you have made.

SAMPLE

Colour the picture.

Student: Date:

Preschool Maths Sheet 10

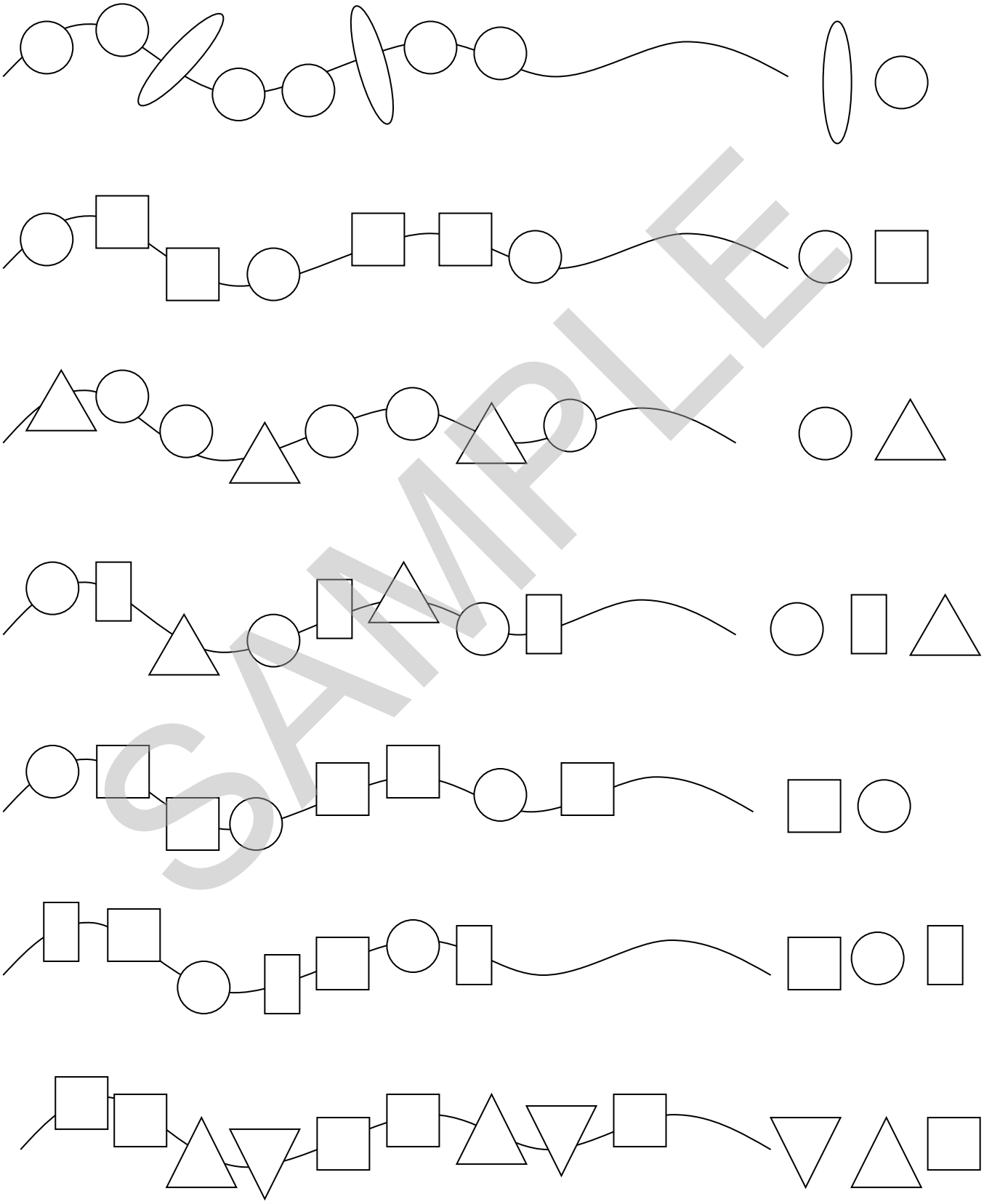

Choose the next bead for the pattern by colouring the right shape.

SAMPLE

Student: Date:

Preschool Maths Sheet 11

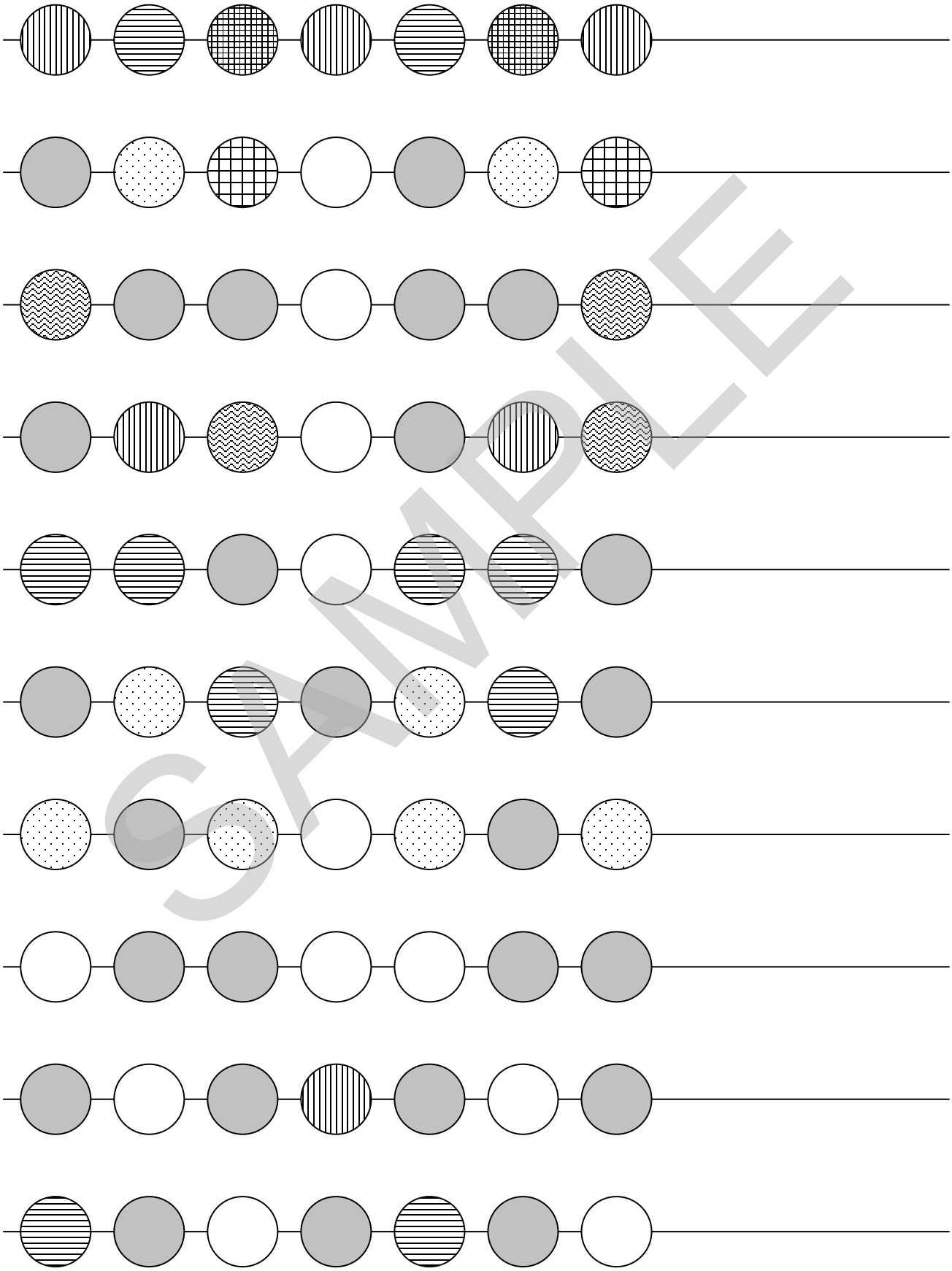

Draw the next 3 beads in the pattern.

SAMPLE

Student: Date:

Preschool Maths Sheet 12

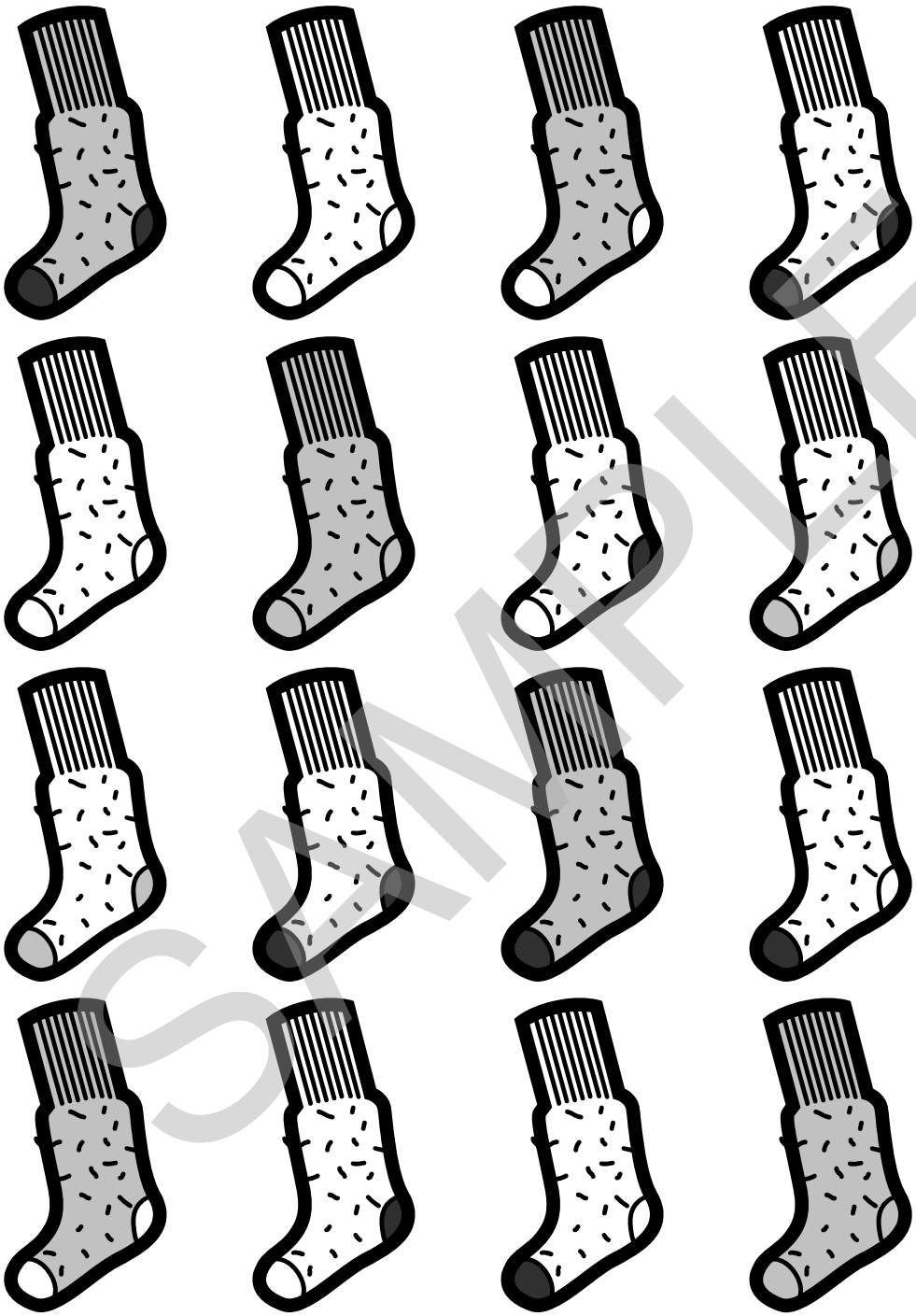

Help mum to match the socks.

SAMPLE

Student: Date:

Preschool Maths Sheet 13

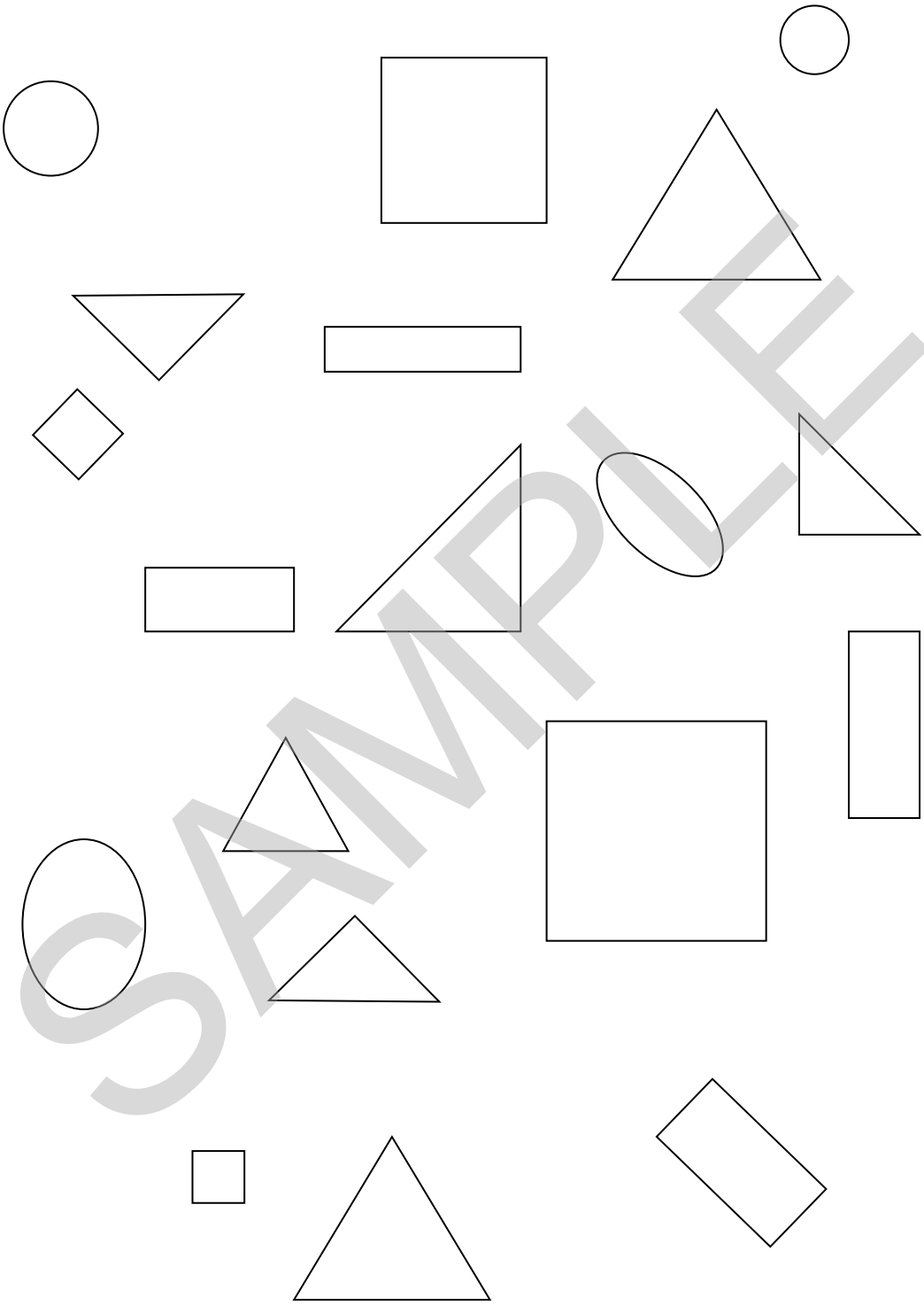

Colour all the triangles yellow.

SAMPLE

How many triangles did you find? _____

Student: Date:

Preschool Maths Sheet 14

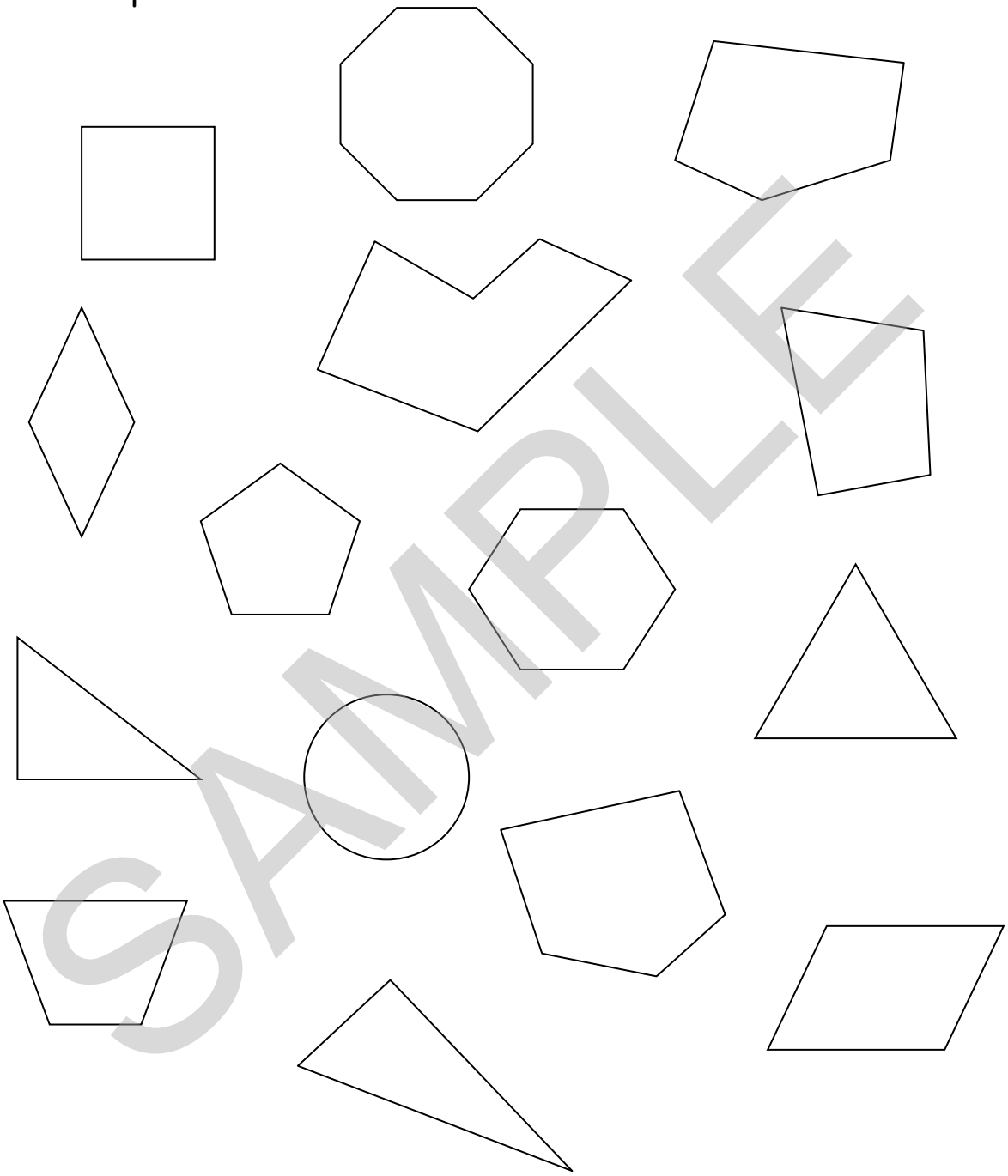

How many straight sides does each shape have? Write the number inside the shape.

Put a spot on every corner.
Count how many corners each shape has.

What do you notice?

SAMPLE

Student: Date:

Preschool Maths Sheet 15

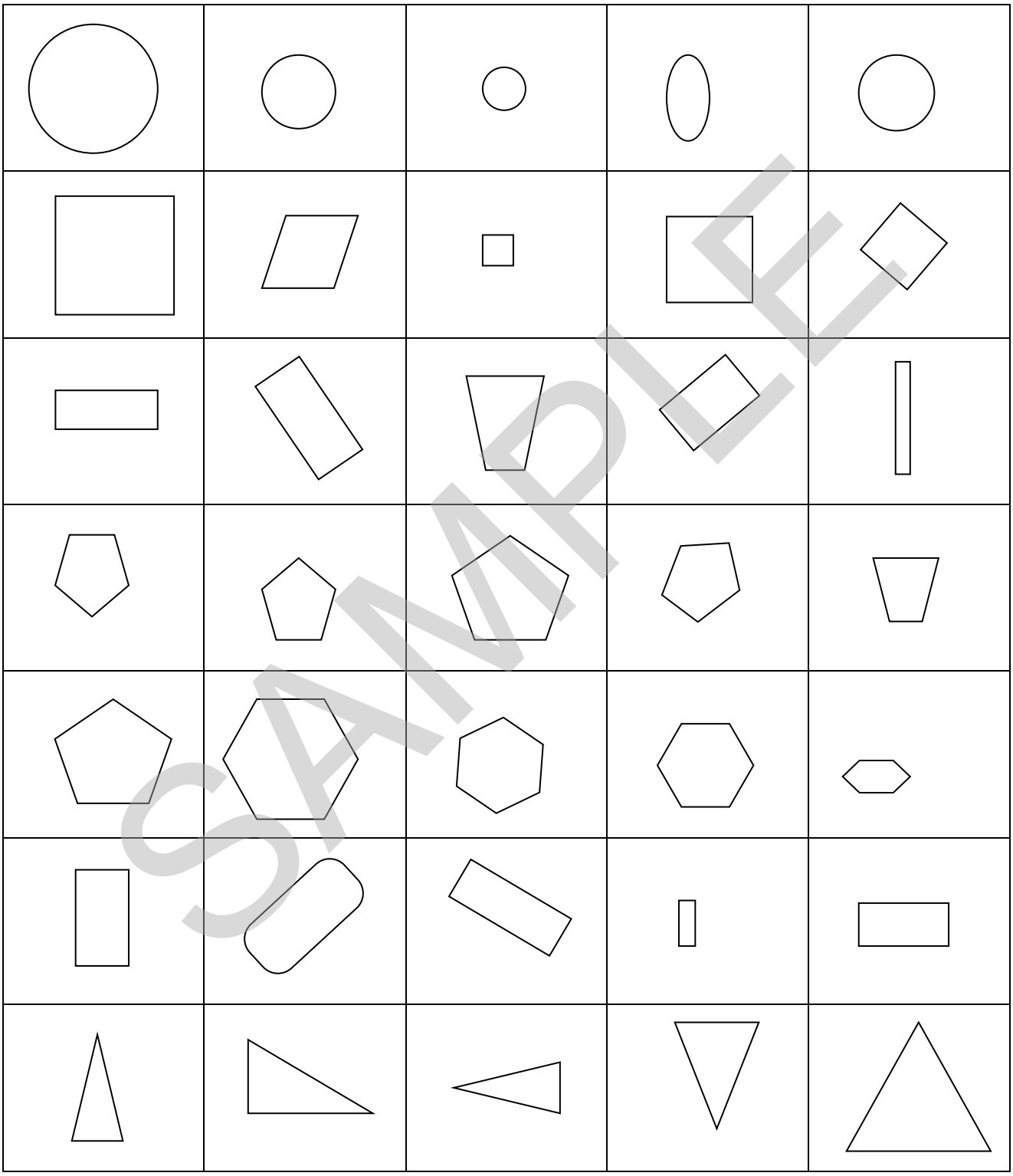

Colour the shape that does not belong with the others in the row.

SAMPLE

Student: Date:

Preschool Maths Sheet 16

Use the shapes.
Make a car and a house and draw them here.

SAMPLE

How many shapes did you use?

rectangles	
squares	
triangles	
circles	

Student: Date:

Preschool Maths Sheet 17

Put a tick to show which is bigger.

An ant		or	an apple?	
A pencil		or	a peanut?	
A squirrel		or	a snake?	

There are different ways something can be bigger.

It can be **taller**. Draw a taller tree.

It can be **wider**. Draw a wider vase.

It can be **longer**. Draw a longer snake.

It can also be **heavier**.

SAMPLE

Student: Date:

Preschool Maths Sheet 18

Put a tick to show which is smaller.

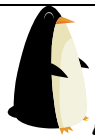 A penguin		or	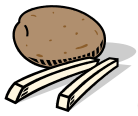 a potato?	
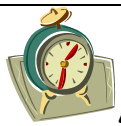 A clock		or	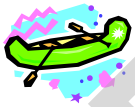 a canoe?	
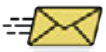 An envelope		or	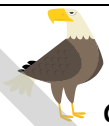 an eagle?	

There are different ways something can be smaller.

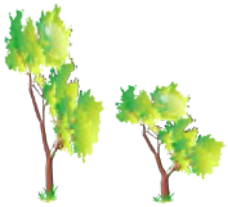

It can be **shorter**. Draw a shorter tree.

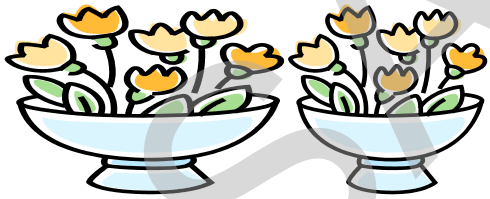

It can be **narrower**. Draw a narrower vase.

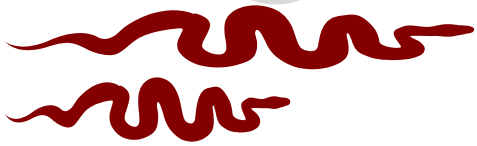

It can be **shorter**. Draw a shorter snake.

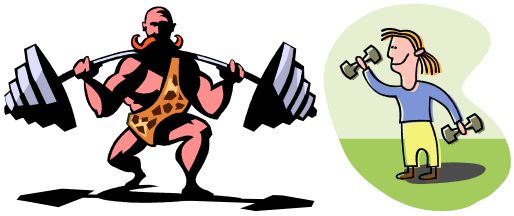

It can also be **lighter**.

SAMPLE

Student: Date:

Preschool Maths Sheet 19

Put a tick under the tallest in each row, and a cross under the shortest.

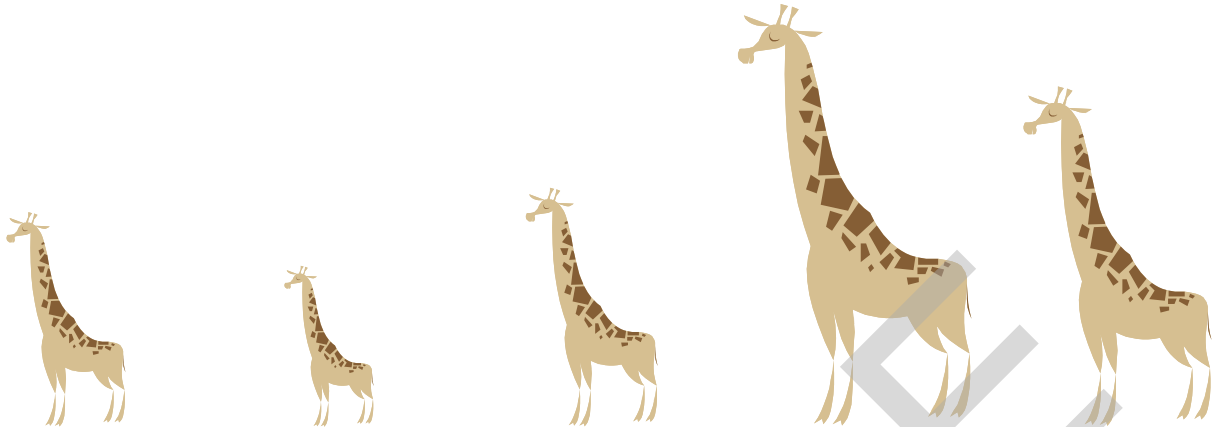

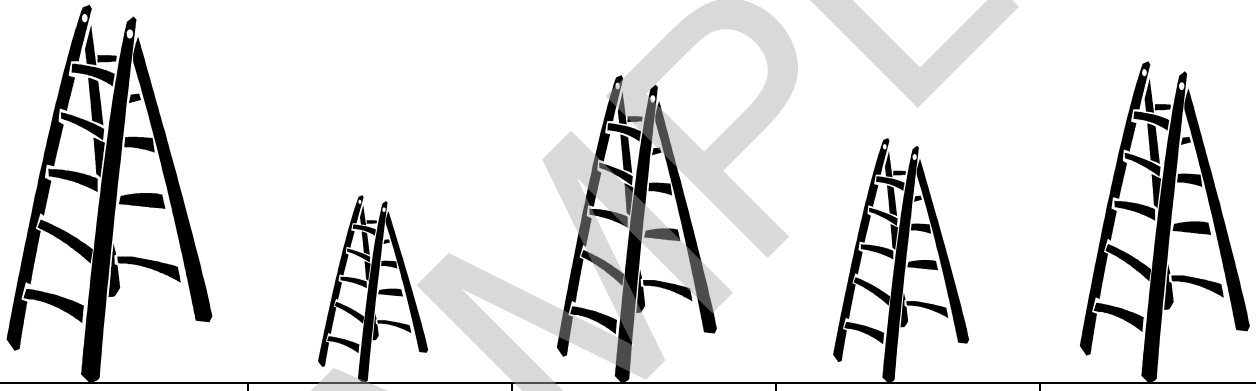

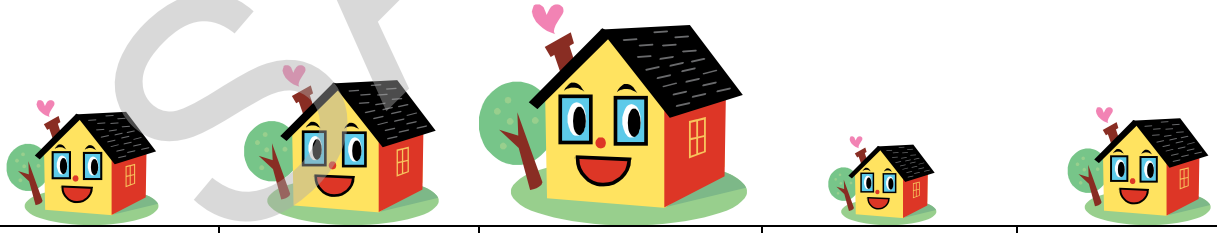

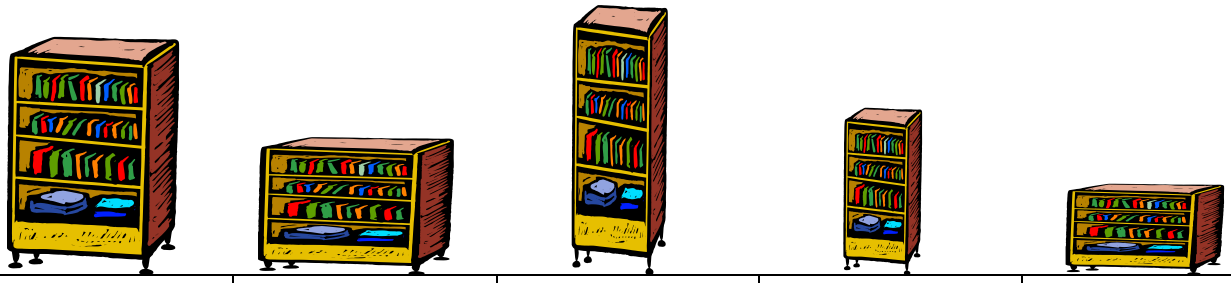

SAMPLE